A necessary condition for non-monotonic dose response, with an application to a kinetic proofreading model – Extended version

Polly Y. Yu[1] and Eduardo Sontag[2]

arXiv:2403.13862v1 [q-bio.MN] 20 Mar 2024

Abstract

Steady state non-monotonic ("biphasic") dose responses are often observed in experimental biology, which raises the control-theoretic question of identifying which possible mechanisms might underlie such behaviors. It is well known that the presence of an incoherent feedforward loop (IFFL) in a network may give rise to a non-monotonic response. It has been conjectured that this condition is also necessary, i.e. that a non-monotonic response implies the existence of an IFFL. In this paper, we show that this conjecture is false, and in the process prove a weaker version: that either an IFFL must exist or both a positive loop and a negative feedback loop must exist. Towards this aim, we give necessary and sufficient conditions for when minors of a symbolic matrix have mixed signs. Finally, we study in full generality when a model of immune T-cell activation could exhibit a steady state non-monotonic dose response.

I. Introduction and background

A dose response curve plots the steady state value of an output (the "response") for a given input (the "dose"). A non-montonic, or biphasic, dose response curve is either a bell-shaped or U-shaped, characterized by low (respectively high) responses at both low dosage and high dosage. Such curves are commonly observed in biology, including the activation of immune T-cells [1]. In this work, we study what mechanisms underlie steady state biphasic responses.

It is well-known that the presence of an incoherent feedforward loop (IFFL) can result in a steady state response that is non-monotonic; see e.g. [2] or the references in [3]. Negative feedback loops (NFBLs) or IFFLs are necessary, as otherwise the theory of monotone systems implies that the steady state response ("input to state characteristic") will be monotonic on input values [4], [5]. (In fact, for monotone systems, even transient responses at any given time also behave monotonically on input magnitude.)

It has been argued that IFFLs are also necessary. For example, in [1, main text & SI section "Negative feedback cannot produce a bell-shaped dose-response"], the authors stated that "models without an incoherent feed-forward loop but with negative feedback… cannot produce a bell-shaped dose-response." That is, the authors conjectured that a biphasic response implies the existence of an IFFL. They justified this claim by performing a numerical search over network architectures, concluding in the statement that "examining these 274 networks showed that the basic mechanism underlying all compatible networks was KPL-IFF" (which is an IFFL from an input to an output). We show that this conjecture is false by providing a counterexample. Furthermore we prove that a weaker version is true: either an IFFL must exist or both a positive and a negative feedback loop must exist.

Towards this aim, we define the notions of *quasi-adaptation* (when the steady state response curve has a vanishing derivative), *biphasic response* (when the derivative changes sign), and finally *stable biphasic response* (where the relevant steady state curve is a stable branch). Biphasic response is an algebraic property, in contrast to stable biphasic response, which is dynamical in nature. We also give necessary and sufficient conditions for when minors of a symbolic matrix have mixed signs, thereby giving necessary conditions for quasi-adaptation. Necessary

This work was partially supported by grants AFOSR FA9550-22-1-0316 and NSF/DMS-2052455.

[1]University of Illinois Urbana Champaign pollyyuwy@gmail.com

[2]Northeastern University e.sontag@northeastern.edu

conditions for stable biphasic response follow from monotone systems theory. The following implication diagrams summarize our results, where all the relevant terms will be defined rigorously.

$$\begin{array}{ccc} \text{Quasi-adaptive} & \Longrightarrow & \text{IFFL}^1 \text{ or PFBL}^2 \\ \Uparrow & & \\ \text{Biphasic} & & \text{IFFL}^1 \text{ or NFBL}^3 \\ \Uparrow & & \Uparrow \\ \text{Stable biphasic} & \Longrightarrow & \text{Not monotone} \end{array}$$

A. Notations

The following are some notations used throughout this paper.

- $\mathbb{R}^n_{\geq}$ and $\mathbb{R}^n_{>}$ are sets of vectors with non-negative and positive components respectively.
- $\hat{\mathbf{e}}_i$ is the ith orthonormal vector of Euclidean space.
- $\hat{\mathbf{e}}_{ij}$ is the matrix with a 1 in the (i,j) position, and zero everywhere else.
- $\mathbf{J}(\gamma,\delta)$ is the submatrix with rows indexed by γ and columns by δ; $\hat{i}$ refers to all indices except i. If $\gamma=\delta$, we write $\mathbf{J}(\gamma)$.
- $\mathbf{J}[\gamma,\delta]=\det\mathbf{J}(\gamma,\delta)$. We write $\mathbf{J}[\gamma]$ for $\mathbf{J}[\gamma,\gamma]$.

In Section II, we work exclusively with a ***signed symbolic matrix*** $\mathcal{J}$, which is a matrix whose (i,j) entry is either a_{ij}, $-a_{ij}$, or 0, where a_{ij} is a variable. A polynomial, e.g., $\det\mathcal{J}$, is said to have ***mixed signs*** if, after all possible cancellations, it has both a positive and a negative term.

II. Graph-theoretic conditions for mixed signs in minors of a signed symbolic matrix

In this section, we give necessary and sufficient conditions for when a (principal or non-principal) minor of a signed symbolic matrix with negative diagonals

$$\mathcal{J}=\begin{pmatrix} - & * & \cdots & \cdots & * \\ * & - & * & \cdots & * \\ \vdots & & & \ddots & \vdots \\ * & \cdots & \cdots & * & - \end{pmatrix}$$

has mixed signs. Typically, $\mathcal{J}$ comes from the Jacobian matrix $\mathbf{J}(\boldsymbol{x})$ of an ODE system $\dot{\boldsymbol{x}}=\boldsymbol{f}(\boldsymbol{x})$; in such cases, we assume $[\mathbf{J}(\boldsymbol{x})]_{ij}=\partial_j f_i(\boldsymbol{x})$ is constant in sign for all $\boldsymbol{x}$.

A. Graph of a signed symbolic matrix

Let $\mathcal{J}$ be a $n\times n$ signed symbolic matrix with negative diagonals. We associate it to its ***J-graph*** G, a directed graph with n nodes and signed edges in the typical sense: for any nodes i,j, there is a positive (respectively negative) edge from i to j if $[\mathcal{J}]_{ji}>0$ (respectively $[\mathcal{J}]_{ji}<0$); otherwise there is no edge from i to j. We denote such an edge as (i,j). By assumption on $\mathcal{J}$, every node has a negative self-loop.

We recall some terms commonly used when working with a signed directed graph. A ***walk*** is a non-empty sequence of directed edges which join a sequence of vertices. A ***path*** is a simple walk, i.e., no repeating vertices possibly with the exception of the first and last node, in which case, it is a ***cycle***. The ***sign*** of a subset of edges

[1] An IFFL from input to output, defined only when input and output are distinct.

[2] When the input is output, a positive feedback loop (PFBL) that is disjoint from the input node. When the input and output are distinct, a PFBL that is vertex-disjoint from an input-output path.

[3] A NFBL that is reachable from the input and to the output.

E is the product of signs of all edges in E. A subset X of nodes or edges is said to be ***reachable from node*** i (respectively ***to node*** j) if there exists a walk from i to each element of X (respectively from every element of X to j). A subset of edges E is a ***disjoint cycle cover*** of G if each connected component is a cycle, and E covers all the nodes of G. Note that cycles in a disjoint cycle cover are vertex-disjoint, and some cycles may be self-loops.

A ***feedback loop*** is a cycle of length at least two. It is a ***positive*** (respectively ***negative***) ***feedback loop*** if its sign is positive (respectively negative). A ***feedforward loop*** (***from*** i ***to*** j) is a pair of paths $P_1 \neq P_2$ that originate from node i, and terminate at node $j \neq i$. It is a ***coherent*** (respectively ***incoherent***) feedforward loop if the signs of P_1, P_2 are the same (respectively opposite). For simplicity, we refer to the above as PFBL, NFBL, CFFL, and IFFL. Designating i as input, and $j \neq i$ as output, we call any path from i to j an ***input-output path*** (I/O path).

Finally, by a subgraph of G, we mean a subset of edges and all the vertices incident on them. Denote by $G(\hat{i}, \hat{j})$ the subgraph obtained by deleting all incoming edges to i and all outgoing edges from j. Where γ is a subset of nodes, by $G(\gamma)$ we mean the subgraph obtained by keeping only the nodes in γ and edges incident on those nodes. For example $G(\hat{1})$ is the subgraph obtained by deleting the node 1 along with any edges coming into or going out of 1.

B. Mixed signs in minors of a signed symbolic matrix

Consider a principal minor $\mathcal{J}[\gamma]$. If $\gamma = \{1, 2, \ldots, n\}$, $\mathcal{J}[\gamma] = \det \mathcal{J}$. Previous works on multiple steady states gave conditions for when $\mathcal{J}[\gamma]$ has mixed signs [6], [7].

Lemma II.1. *Let $\mathcal{J}$ be a $n \times n$ signed symbolic matrix with negative diagonals, and let G be its J-graph. Let $\gamma \subseteq \{1, 2, \ldots, n\}$. The polynomial $\mathcal{J}[\gamma]$ has mixed signs if and only if $G(\gamma)$ has a positive feedback loop.*

Proof. Suppose $\gamma = \{1, 2, \ldots, n\}$. By Leibniz formula

$$\det \mathcal{J} = \sum_{\sigma \in S_n} \operatorname{sgn}(\sigma) \prod_{i=1}^{n} [\mathcal{J}]_{\sigma(i),i} =: \sum_{\sigma \in S_n} T_\sigma,$$

where the term T_σ is a monomial, and it is nonzero if and only if $[\mathcal{J}]_{\sigma(i),i} \neq 0$ for all i. In other words, any nonzero term T_σ is in a one-to-one correspondence with a disjoint cycle cover E_σ of G. Moreover, the monomials for different σ are algebraically independent, so $\mathcal{J}$ has mixed signs if and only if there are $\sigma, \eta \in S_n$ such that $\operatorname{sgn}(T_\sigma) \operatorname{sgn}(T_\eta) = -1$.

For any $T_\sigma \neq 0$, let $\sigma = \tau_1 \cdots \tau_p$ be its non-trivial cycle decomposition. Let $\theta_1, \ldots, \theta_q$ be its fixed points, and $\Theta := \{i : \sigma(i) = i\}$. Recall that $\operatorname{sgn}(\sigma) = \prod_j \operatorname{sgn}(\tau_j)$ and $\operatorname{sgn}(\tau_j) = (-1)^{|\tau_j|+1}$. Since $[\mathcal{J}]_{\sigma(i),i} \neq 0$ if and only if $(i, \sigma(i))$ is an edge in G, each τ_j corresponds to a FBL C_j in E_σ, and each θ_j corresponds to a self-loop. The sign of T_σ is given by

$$\begin{aligned}\operatorname{sgn}(T_\sigma) &= \left[\prod_{i \in \Theta} \operatorname{sgn}([\mathcal{J}]_{i,i})\right] \left[\prod_{j=1}^{p} (-1)^{|\tau_j|+1} \operatorname{sgn}(C_j)\right] \\ &= (-1)^n (-1)^p \prod_{j=1}^{p} \operatorname{sgn}(C_j),\end{aligned}$$

where the product is determined by the number of NFBL among the p feedback loops in E_σ. Thus

$$\operatorname{sgn}(T_\sigma) = (-1)^n (-1)^{\#\text{PFBL in } E_\sigma}.$$

The fact that every node has a self-loop implies that there is a term T_{id} with sign $(-1)^n$. Clearly the lack of PFBL would imply that all terms have sign $(-1)^n$, and so $\det \mathcal{J}$ has no mixed signs. Conversely, if there is at

least one PFBL C, the collection of C and self-loops on nodes not traversed by C form a disjoint cycle cover, whose corresponding term has sign $(-1)^{n+1}$.

The proof for when $|\gamma| < n$ is identical when considering the subgraph $G(\gamma)$. $\square$

Lemma II.2. *Let $\mathcal{J}$ be a $n \times n$ signed symbolic matrix with negative diagonals, and let G be its J-graph. Designate i as input and j as output with $j \neq i$.*

1) *The non-principal minor $\mathcal{J}[\hat{i}, \hat{j}]$ is identically zero if and only if G has no input-output path.*
2) *Suppose G has an input-output path. Then $\mathcal{J}[\hat{i}, \hat{j}]$ has mixed signs if and only if either G has an incoherent feedforward loop from i to j, or G has a positive feedback loop and an input-output path that are vertex-disjoint.*

Proof. Without loss of generality, let $i = 1$ and $j = n$. Then

$$\mathcal{J}[\hat{1}, \hat{n}] = (-1)^{n+1} \det \left(\begin{array}{ccc|c} 0 & \cdots & 0 & 1 \\ \hline & & & 0 \\ & \mathcal{J}(\hat{1}, \hat{n}) & & \vdots \\ & & & 0 \end{array}\right).$$

Denote the above matrix as $\mathcal{A}$. Its J-graph $\tilde{G}$ can be obtained from $G(\hat{1}, \hat{n})$ adding a positive edge from n to 1. Again by Leibniz formula, $\mathcal{J}[\hat{1}, \hat{n}] = \sum_{\sigma \in S_n} (-1)^{n+1} \operatorname{sgn}(\sigma) [\mathcal{A}]_{\sigma(i),i}$, where we denote each term as T_σ. Clearly $T_\sigma \neq 0$ implies that $\sigma(n) = 1$, in which case let $\sigma = \tau_1 \cdots \tau_p$ be its non-trivial cycle decomposition, where $\tau_1(n) = 1$. Since any I/O path P in G is associated to the cycle $P \cup (n, 1)$ in $\tilde{G}$, the presence of an I/O path implies $\mathcal{J}[\hat{1}, \hat{n}] \not\equiv 0$. Conversely, $\mathcal{J}[\hat{1}, \hat{n}] \not\equiv 0$ implies τ_1 corresponds to a cycle C_1 in $\tilde{G}$ containing the edge $(n, 1)$, but then $C_1 \setminus (n, 1)$ is an I/O path in G. This proves 1.

Now suppose G has an I/O path, and consider any $T_\sigma \neq 0$, which corresponds to a disjoint cycle cover $\tilde{E}_\sigma$ of $\tilde{G}$. Let $E_\sigma = (\tilde{E}_\sigma \setminus C_1) \cup P$; this is a vertex-disjoint collection of cycles and an I/O path in $G(\hat{1}, \hat{n})$. Each $T_\sigma \neq 0$ is uniquely associated to such a subgraph E_σ. Clearly there is a one-to-one correspondence between self-loops in $\tilde{E}_\sigma$ and those in E_σ; between the cycles $C_2, \ldots, C_p$; between C_1 and P. So $\operatorname{sgn}(T_\sigma) = \operatorname{sgn}(P)(-1)^{\#\text{PFBL in } E_\sigma}$ because

$$\operatorname{sgn}(T_\sigma) = (-1)^{n+1} \left[(-1)^n (-1)^p \operatorname{sgn}(P) \prod_{j=2}^{p} \operatorname{sgn}(C_j) \right].$$

To prove one direction of 2, suppose two I/O paths P, Q form an IFFL. Choosing P and self-loops on all nodes not visited by P returns a vertex-disjoint collection E_σ of G that covers all nodes. Similarly, let E_η be such a collection containing Q. As neither collection has any FBL at all, $\operatorname{sgn}(T_\sigma) \operatorname{sgn}(T_\eta) = \operatorname{sgn}(P) \operatorname{sgn}(Q) = -1$. If instead, suppose there is a PFBL C that is vertex-disjoint from the I/O path P. The subgraph E_ξ consisting of P, C and self-loops for all remaining nodes is associated to a nonzero term T_ξ. Moreover, $\operatorname{sgn}(T_\sigma) \operatorname{sgn}(T_\xi) = -1$.

To prove the other direction of 2, suppose that $\mathcal{J}[\hat{1}, \hat{n}]$ has mixed signs, say $T_\sigma T_\eta < 0$. Let E_σ, E_η be the corresponding subgraphs, where E_σ contains the I/O path P, and E_η contains Q. If P and Q form an IFFL, we are done. Suppose instead that $\operatorname{sgn}(P) = \operatorname{sgn}(Q)$. Then

$$-1 = \operatorname{sgn}(T_\sigma) \operatorname{sgn}(T_\eta) = (-1)^{\#\text{PFBL in } E_\sigma} (-1)^{\#\text{PFBL in } E_\eta}.$$

Consequently, there is at least one PFBL in either E_σ or E_η, which is disjoint from P or Q respectively. $\square$

III. Quasi-adaptation and biphasic response for input-output systems

In this section, we consider the steady state response curves of input-output systems with single input, using one of three types of controls. By single input, we mean that the control affects only one variable, which without loss of generality, we assume to be x_1. We give necessary conditions for when the steady state response curve has a vanishing derivative, when the derivative changes sign, and when an asymptotically stable branch changes direction.

Throughout this work, we consider the following system with output $y = x_j$ for some j:

$$\dot{\boldsymbol{x}} = \boldsymbol{F}(\boldsymbol{x}, u) := \boldsymbol{f}(\boldsymbol{x}) + \hat{\mathbf{e}}_1 g(u, x_1), \tag{1}$$

where $\boldsymbol{f} : \mathbf{X} \subset \mathbb{R}^n \to \mathbb{R}^n$ is C^1, $u \in J$ for some interval $J \subset \mathbb{R}$. We assume that for all $\boldsymbol{x} \in \mathbf{X}$, the entries in the Jacobian matrix $\frac{\partial \boldsymbol{f}}{\partial \boldsymbol{x}}$ have constant signs, and that the diagonal entries are negative. We denote a solution to (1) with initial state $\boldsymbol{x}(0)$ by $\phi(t, \boldsymbol{x}(0), u)$.

In addition, we assume

$$\forall u_0 \in J \ \exists \boldsymbol{x}_0 \in \mathbf{X} \text{ such that } \boldsymbol{F}(\boldsymbol{x}_0, u_0) = \mathbf{0}, \text{ and } \frac{\partial \boldsymbol{F}}{\partial \boldsymbol{x}}(\boldsymbol{x}_0, u_0) \text{ has full rank.} \tag{A0}$$

Sometimes we make the stronger assumption:

$$\begin{gathered} \forall u_0 \in J \ \exists \boldsymbol{x}_0 \in \mathbf{X} \text{ such that } \boldsymbol{F}(\boldsymbol{x}_0, u_0) = \mathbf{0}, \ \frac{\partial \boldsymbol{F}}{\partial \boldsymbol{x}}(\boldsymbol{x}_0, u_0) \text{ is Hurwitz, and} \\ \exists \epsilon > 0 \colon \forall u \in B_\epsilon(u_0) \ \forall \boldsymbol{x}(0) \in \mathbf{X} \ \exists \boldsymbol{x}^*(u) \in \mathbf{X} \colon \boldsymbol{F}(\boldsymbol{x}^*(u), u) = \mathbf{0} \text{ and } \phi(t, \boldsymbol{x}(0), u) \to \boldsymbol{x}^*(u). \end{gathered} \tag{A1}$$

Assumption (A0) insures the existence of smooth curves of equilibria: by the Implicit Function Theorem (IFT), we know that for every u_0 and every $\boldsymbol{x}_0$ such that $\boldsymbol{F}(\boldsymbol{x}_0, u_0) = \mathbf{0}$, there is an $\epsilon > 0$ and a continuously differentiable steady state curve $\boldsymbol{x}^*(u)$ for $u \in B_\epsilon(u_0)$ with $\boldsymbol{x}^*(u_0) = \boldsymbol{x}_0$.

The set of assumptions in (A0) and (A1) are somewhat redundant. Clearly assumption (A1) implies (A0), since a Hurwitz matrix has full rank. In addition, since eigenvalues depend continuously on matrix entries, the Hurwitz property implies that the curve of equilibria $\boldsymbol{x}^*(u)$, insured to exist by the IFT, has the property that $\boldsymbol{x}^*(u)$ is an asymptotically stable equilibrium for each u in a possibly smaller neighborhood of $B_\epsilon(u_0)$. Moreover, one could use a converse Lyapunov theorem to guarantee an invariant region for small variations in the nominal u_0.

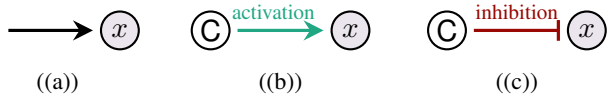

Fig. 1: Representations of control via (a) flow, (b) activation, and (c) inhibition.

The three types of controls we are considering are:

1) **Flow**: $g(u, x_1) = u$,
2) **Activation**: $g(u, x_1) = (u + k_{\text{on}})(x_T - x_1) - k_{\text{off}} x_1$,
3) **Inhibition**: $g(u, x_1) = k_{\text{on}}(x_T - x_1) - (u + k_{\text{off}}) x_1$,

where $x_T, k_{\text{on}}, k_{\text{off}} > 0$ are constants. The cases of activation and inhibition were motivated by biochemical systems; we elaborate on this in Section III-A. In this context, u is proportional to the concentration of some external species C, which we assume to be non-negative. Implicitly, there is an inactive form of the species X_1 with concentration $I = x_T - x_1$. The state space is naturally restricted to $0 \le x_1 \le x_T$.

As is often done, we can depict the input and output of (1) on the J-graph of $\frac{\partial \boldsymbol{f}}{\partial \boldsymbol{x}}$. At the output node, we add an outgoing edge. When the input is a flow, we add an incoming edge (Fig. 1(a)). When the input is activation (respectively inhibition) by C, we use a decorated edge, like the one in Fig. 1(b) (respectively Fig. 1(c)). We call the resulting graph the ***J-graph of the input-output system*** (1).

Intuitively, a non-monotonic steady state response for x_j requires $\partial_u x_j^*$ to change sign. We define *quasi-adaptation* as when the derivative vanishes, a phenomenon also known as *infinitesimal homeostasis* [8].

Definition III.1. The input-output system (1) under assumption (A0) with output x_j is said to be ***quasi-adaptive*** if there exists $u_0 \in J$ such that $\partial_u x_j^*(u_0) = 0$. The system is said to exhibit ***biphasic response*** if there exist $u_1, u_2 \in J$ such that $[\partial_u x_j^*(u_1)][\partial_u x_j^*(u_2)] < 0$.

Quasi-adaptation and biphasic response are properties of a branch of steady states. There is no a priori assumption of uniqueness or stability. We present in Example III.12 a system with two branches of steady states, where the unstable branch is biphasic (Fig. 4(b)). For the purpose of applications, one is often interested in a stable biphasic branch.

Definition III.2. The input-output system (1) under assumption (A1) with output x_j is said to exhibit ***stable biphasic response*** if $x_j^*(u)$ is biphasic and asymptotically stable.

A. Activation or inhibition by an external species

Two of the controls we are considering, activation and inhibition, are nonlinear controls. Their forms of $g(u, x_1)$ are inspired by processes in biochemical systems under mass-action kinetics. This section establishes the connection between $g(u, x_1)$ and the chemical motivation. For a concrete example illustrating the lemmas in this section, see Appendix A.

We assume that the species X_1 can be in an active form or inactive form, whose concentration is $I := x_T - x_1$, and the species is activated (or inhibited) by some external species C in a catalytic manner.

Definition III.3. We say C ***activates*** X to refer to the reactions $\mathsf{X}_I \rightleftharpoons \mathsf{X}$ and $\mathsf{C} + \mathsf{X}_I \to \mathsf{C} + \mathsf{X}$, along with the conservation law $I + x = x_T$, where X_I is the inactive form of X. Similarly, we say C ***inhibits*** X to refer to the reactions $\mathsf{X}_I \rightleftharpoons \mathsf{X}$ and $\mathsf{C} + \mathsf{X} \to \mathsf{C} + \mathsf{X}_I$, along with the conservation law $I + x = x_T$.

We show that the form of $g(u, x_1)$ results from eliminating the variable for the inactive form (under mass-action kinetics). This justify calling the input-output system (1) one in which X_1 is activated/inhibited by an external species.

Lemma III.4. *For constants $k, x_T > 0$, consider the system*

$$\begin{aligned} \dot{I} &= k_{off} x_1 - k_{on} I - \lambda(C, x_1, I) \\ \dot{x}_1 &= f_1(x_1, \ldots, x_n) - k_{off} x_1 + k_{on} I + \lambda(C, x_1, I) \\ \dot{x}_i &= f_i(x_1, \ldots, x_n) \qquad \forall i = 2, 3, \ldots, n, \end{aligned} \tag{2}$$

where $x_1 + I = x_T$, $\dot{C} = h(C)$ with $C \geq 0$, and for some constant $k > 0$, $\lambda(C, x_1, I) = kIC$ in the case of activation (or $\lambda(C, x_1, I) = -kx_1C$ in the case of inhibition). Eliminating the variable I, we obtain the system (1) *with $u = kC$. Moreover, the interval $[0, x_T]$ is forward-invariant for x_1, and $x_1 \neq 0, x_T$ at steady state.*

Proof. From (2), we substitute $x_T - x_1$ for I, and note that $g(u, x_1) = -k_{\text{off}} x_1 + k_{\text{on}}(x_T - x_1) + \lambda(C, x_1, I)$, where $u = kC$.

Next, we show that $[0, x_T]$ is forward-invariant for x_1. As the proofs for the two cases are very similar, we focus on the case of activation. Consider $\dot{I}$ in (2). If $I = 0$, then $x_1 = x_T$ and $\dot{I} = k_{\text{off}} x_T > 0$. On the other hand,

$I = x_T$ implies $x_1 = 0$ and $\dot{I} = -(k_{\text{on}} + u)x_T < 0$. Thus $[0, x_T]$ is forward-invariant for I, so $0 \le x_1 \le x_T$. When $x_1 = 0$ or x_T, the above calculations imply $\dot{I} \neq 0$, so $\dot{x}_1 \neq 0$. □

Next, we show that the J-graph G for (1) contains as a subgraph the J-graph of $\frac{\partial \boldsymbol{f}}{\partial \boldsymbol{x}}$.

Lemma III.5. *Assume the setup in Lemma III.4. Let G be the J-graph of input-output system with a decorated edge for activation/inhibition, and let $\mathbf{J}$ be the Jacobian matrix of* (1)*, i.e., after eliminating I. Then the J-graph of $\mathbf{J}$ is precisely G ignoring the decoration on the activation (respectively inhibition) edge. Moreover, the J-graph of $\frac{\partial \boldsymbol{f}}{\partial \boldsymbol{x}}$ is obtained from G by deleting the output edge, the node for C, and its incident edge (C, x_1).*

Proof. Consider the case for activation. The full system is given by (2), along with $\dot{C} = h(C)$. Then $\mathbf{J} = \frac{\partial \boldsymbol{f}}{\partial \boldsymbol{x}} - \hat{\mathbf{e}}_{11}(k_{\text{on}} + k_{\text{off}} + kC)$. Since $\frac{\partial f_1}{\partial x_1} < 0$, $\frac{\partial f_j}{\partial C} = 0$ for all $j \neq 1$, and $\frac{\partial}{\partial C}\left[f_1(\boldsymbol{x}) + g(kC, x_1)\right] = k(x_T - x_1) \ge 0$, the J-graphs of (1) and $\mathbf{J}$ are the same, if we ignore the decoration on the edge (C, x_1). Deleting the input and output edges on G, we obtain the J-graph for $\frac{\partial \boldsymbol{f}}{\partial \boldsymbol{x}}$.

For inhibition, the proof is analogous, the only difference being $\frac{\partial}{\partial C}[f_1(\boldsymbol{x}) + g(kC, x_1) = -kx_1 \le 0$. □

So far we have focused on activation/inhibition of the input variable. However, the results in all of Section III applies even when some of the edges between x_i are decorated as "activation" or "inhibition". As the general statement is messier than the idea, we present an extended example in Appendix B.

B. Conditions for quasi-adaptation and biphasic response

Theorems III.8 and III.9 below contain necessary conditions for quasi-adaptation, and also biphasic response by the smoothness of $\boldsymbol{x}^*(u)$ granted by assumption (A0). The two theorems consider separately when the input and output are the same vs. distinct.

Lemma III.6. *Consider the input-output system* (1) *under assumption (A0). Let $\boldsymbol{x}^*(u)$ be a steady state curve defined for all $u \in J$, and $\mathbf{J}^* = \frac{\partial \boldsymbol{f}}{\partial \boldsymbol{x}}(\boldsymbol{x}^*(u))$. Let x_j be the output for a fixed $j = 1, \ldots, n$. In the case of*

1) ***Flow:***

$$\frac{\partial x_j^*}{\partial u} = \frac{(-1)^j \mathbf{J}^*[\hat{1}, \hat{j}]}{\det \mathbf{J}^*},$$

2) ***Activation:***

$$\frac{\partial x_j^*}{\partial u} = \frac{(-1)^j (x_T - x_1^*) \mathbf{J}^*[\hat{1}, \hat{j}]}{\det(\mathbf{J}^* - \hat{\mathbf{e}}_{11}\left[u + k_{on} + k_{off}\right])},$$

3) ***Inhibition:***

$$\frac{\partial x_j^*}{\partial u} = \frac{(-1)^{j+1} x_1^* \mathbf{J}^*[\hat{1}, \hat{j}]}{\det(\mathbf{J}^* - \hat{\mathbf{e}}_{11}\left[u + k_{on} + k_{off}\right])}.$$

Proof. Consider the case of flow. Along the steady state curve $\boldsymbol{x}^*(u)$, $\mathbf{0} = \boldsymbol{f}(\boldsymbol{x}^*) + \hat{\mathbf{e}}_1 u$. Implicitly differentiating, $\mathbf{0} = \mathbf{J}^* \partial_u \boldsymbol{x}^* + \hat{\mathbf{e}}_1$, which when solved using Cramer's rule gives the result.

The calculation for inhibition is nearly identical to activation, so we focus on the latter. Along $\boldsymbol{x}^*(u)$, $\mathbf{0} = \boldsymbol{f}(\boldsymbol{x}^*) + \hat{\mathbf{e}}_1\left[(u + k_{\text{on}})(x_T - x_1^*) - k_{\text{off}} x_1^*\right]$. Implicitly differentiating, $\mathbf{0} = \mathbf{A} \cdot \partial_u \boldsymbol{x}^* + \hat{\mathbf{e}}_1(x_T - x_1^*)$, where $\mathbf{A} = \mathbf{J}^* - \hat{\mathbf{e}}_{11}(u + k_{\text{on}} + k_{\text{off}})$. Cramer's rule tells us that $\partial_u x_j^* = (-1)^j (x_T - x_1^*) \frac{\mathbf{A}[\hat{1}, \hat{j}]}{\det \mathbf{A}}$. Since the only difference between $\mathbf{A}$ and $\mathbf{J}^*$ occurs in the first row, $\mathbf{A}[\hat{1}, \hat{j}] = \mathbf{J}^*[\hat{1}, \hat{j}]$. □

Let $\boldsymbol{\mathcal{J}}$ be the signed symbolic matrix consistent with $\mathbf{J}(\boldsymbol{x}) = \frac{\partial \boldsymbol{f}}{\partial \boldsymbol{x}}$, i.e., $[\boldsymbol{\mathcal{J}}]_{ij} > 0$ if and only if $\frac{\partial f_i}{\partial x_j} > 0$ and similarly for zero and negative entries. If $\boldsymbol{\mathcal{J}}[\hat{1}, \hat{j}] \equiv 0$, then $\mathbf{J}[\hat{1}, \hat{j}](\boldsymbol{x}) = 0$ for all $\boldsymbol{x} \in \mathbf{X}$; for $\mathbf{J}(\boldsymbol{x})$ coming from (1), this implies that $x_j^*(u)$ is independent of u, i.e., x_j^* exhibits "perfect adaptation" (in control-theoretic terms,

zero DC gain, or disturbance rejection of constant disturbances). Lemma III.6 also give necessary conditions for quasi-adaptation and biphasic response.

Lemma III.7. *Consider the input-output system* (1) *under assumption (A0). Let $\mathcal{J}$ be the signed symbolic matrix consistent with $\frac{\partial \boldsymbol{f}}{\partial \boldsymbol{x}}$. Let x_j be the output for any fixed j. If the polynomial $\mathcal{J}[\hat{1}, \hat{j}]$ is not identically zero and it has no mixed signs, then the system cannot be quasi-adaptive, nor can it exhibit biphasic response.*

Proof. Let $\mathbf{J}^* = \frac{\partial \boldsymbol{f}}{\partial \boldsymbol{x}}(\boldsymbol{x}^*(u))$. Under (A0), the steady state curve $\boldsymbol{x}^*(u)$ is C^1, so $\partial_u x_j^*$ cannot be singular, and the denominators in the expressions in Lemma III.6 cannot be zero or change sign. Thus, quasi-adaptation occurs if and only if the numerator vanishes in the relevant expression for $\partial_u x_j^*$. Similarly, biphasic response occurs if and only if the numerator changes sign, which by continuity of $\partial_u x_j^*$, necessarily means vanishing. We focus on when $\partial_u x_j^*$ vanishes.

In the case of flow, the numerator in question is, up to sign, $\mathbf{J}^*[\hat{1}, \hat{j}]$. For activation, it is $(x_T - x_1^*)\mathbf{J}^*[\hat{1}, \hat{j}]$, and for inhibition $x_1^* \mathbf{J}^*[\hat{1}, \hat{j}]$. Because $\mathcal{J}[\hat{1}, \hat{j}]$ is not identically zero and has no mixed signs, $\mathbf{J}^*[\hat{1}, \hat{j}] \neq 0$, as it is obtained by substituting $\partial_j f_i(\boldsymbol{x}^*)$ into the relevant entries of $\mathcal{J}$. In the cases of activation and inhibition, by Lemma III.4, $x_1^*(u) \neq x_T$ and $x_1^*(u) \neq 0$ for any u. □

We proved more than what we claimed in Lemma III.7: if $\mathcal{J}[\hat{1}, \hat{j}]$ is not zero and has no mixed signs, then as a function of $\boldsymbol{x}$, $\frac{\partial \boldsymbol{f}}{\partial \boldsymbol{x}}[\hat{1}, \hat{j}]$ can never vanish.

Theorem III.8. *Consider the input-output system* (1) *under assumption (A0) with output x_1, and let G be its J-graph. If G has no positive feedback loop disjoint from the node x_1, the system cannot be quasi-adaptive, nor can it exhibit biphasic response.*

Proof. Let $\mathcal{J}$ be the signed symbolic matrix consistent with $\frac{\partial \boldsymbol{f}}{\partial \boldsymbol{x}}$. By Lemma III.7, it suffices to show that $\mathcal{J}[\hat{1}, \hat{1}] \not\equiv 0$ and it has no mixed signs. Let $\tilde{G}$ be the J-graph of $\frac{\partial \boldsymbol{f}}{\partial \boldsymbol{x}}$, and thus the J-graph of $\mathcal{J}$. By Lemma II.1, $\mathcal{J}$ has no mixed if and only if $\tilde{G}(\hat{1})$ has no PFBL. This is equivalent to G having no PFBL that is disjoint from the input/output node x_1, since $\tilde{G}$ is G without the input/output edges by Lemma III.5. □

Theorem III.9. *Consider the input-output system* (1) *under assumption (A0) with output x_j where $j \neq 1$, and let G be its J-graph.*

1) *If G has no input-output path, then the steady state response $x_j^*(u)$ is independent of u.*
2) *Suppose G has an input-output path. If G has neither an incoherent feedforward loop from input to output, nor a positive feedback loop that is vertex-disjoint from some input-output path, then the system cannot be quasi-adaptive, nor can it exhibit biphasic response.*

Proof. Without loss of generality, let x_n be the output. Let $\mathcal{J}$ be the signed symbolic matrix consistent with $\mathbf{J}^* = \frac{\partial \boldsymbol{f}}{\partial \boldsymbol{x}}(\boldsymbol{x}^*(u))$, and let $\tilde{G}$ be the J-graph of $\mathcal{J}$, obtained from G by deleting the input and output edges. There is an I/O path, i.e., from x_1 to x_j, in $\tilde{G}$ if and only if there is one in G. So if G has no I/O path, $\mathcal{J}[\hat{1}, \hat{n}] \equiv 0$, hence $\mathbf{J}^*[\hat{1}, \hat{n}] = 0$ for all u. Claim 1 follows from Lemma III.6.

Suppose G has an I/O path, so $\mathcal{J}[\hat{1}, \hat{n}] \not\equiv 0$. By Lemma III.7, it suffices to show that $\mathcal{J}[\hat{1}, \hat{n}]$ has no mixed signs. The subgraphs listed in 2 are in G if and only if they are in $\tilde{G}$, so by Lemma II.2 we conclude that $\mathcal{J}[\hat{1}, \hat{n}]$ has no mixed signs. □

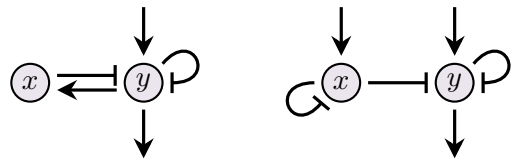

Remark III.10. The classical adapting integral feedback and IFFL linear systems (see for example [9, Section 6.1]) do not fall under our results. For the integral feedback system, whose J-graph is shown in Fig. 2(a), there is no self-loop on x. The IFFL linear system, whose J-graph is in Fig. 2(b), is not a single-input system.

((a)) ((b))

Fig. 2: Our theorems are silent on the (a) adapting integral feedback and (b) IFFL linear systems.

Example III.

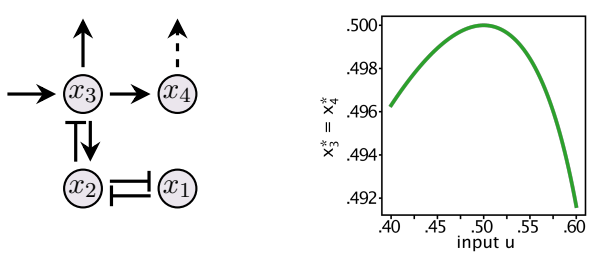

11. We present counterexamples to the claim in [1] that an IFFL is necessary for stable biphasic response; this example first appeared in [10]. Consider the input-output system on $\mathbb{R}^4_{\geq}$ with control $u \in [0.4, 0.6]$ and output x_3 (and another system with output x_4):

$$\begin{aligned} \dot{x}_1 &= -x_1 + f(x_2) \\ \dot{x}_2 &= h(x_1) - x_2 + x_3 \\ \dot{x}_3 &= h(x_2) - 2x_3 + u \\ \dot{x}_4 &= x_3 - x_4, \end{aligned} \tag{3}$$

where $f(s) = e^{1-\sigma(s)}$, $h(s) = \frac{1}{2}e^{2(1-\sigma(s))}$, and

$$\sigma(s) = \begin{cases} 0.8 & 0 \leq s < 0.8 \\ s & 0.8 \leq s \leq 1.2 \\ 1.2 & 1.2 \leq s \end{cases}.$$

Both x_3 and x_4 exhibit stable biphasic response curves where $x_3^*(u) = x_4^*(u)$, as shown in Fig. 3(b). Moreover, the J-graph, shown in Fig. 3(a), has no IFFL. Whether the output is x_3 or x_4, the PFBL between x_1 and x_2 and the NFBL between x_2 and x_3 are necessary for stable biphasic response. (Full detail can be found in Appendix C.)

((a)) ((b))

Fig. 3: (a) The J-graph of the input-output systems from Example III.11, with x_3 being the output in one, and x_4 in the other. (b) The system exhibits stable biphasic response in x_3 and x_4. The positive feedback loop between x_1 and x_2 and negative feedback loop between x_2 and x_3 are necessary for the non-monotonic steady state response curve.

Example III.

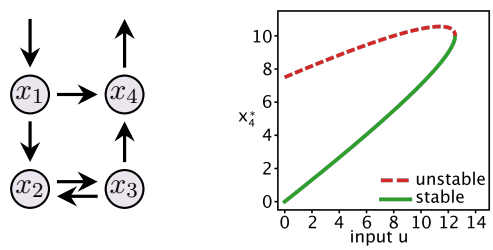

12. This example illustrates that Theorems III.8 and III.9 do not assume stability of the response

curve. Consider the following system on $\mathbb{R}^4_{\geq}$:

$$\begin{aligned}
\dot{x}_1 &= u - 2x_1 \\
\dot{x}_2 &= x_1 + x_3 - 2x_2^2 + \frac{x_3^2}{4} \\
\dot{x}_3 &= -\frac{7x_3}{4} + x_2^2 \\
\dot{x}_4 &= x_1 + \frac{3x_3}{4} - x_4,
\end{aligned} \tag{4}$$

where $u \in [0, 12.5]$ is the control parameter, and x_4 the output. Fig. 4(a) shows the J-graph of the system, which does not have an IFFL. The system has two branches of steady states (Fig. 4(b)), one of which is stable, and the other unstable. The unstable branch is non-monotonic. Without the PFBL between x_2 and x_3, this system cannot exhibit biphasic response. (Full detail can be found in Appendix D.)

((a)) ((b))

Fig. 4: (a) The J-graph of the system from Example III.12. (b) The system has two branches of steady states: a stable monotontic branch and an unstable non-monotonic branch. The positive feedback loop between x_2 and x_3 is necessary for biphasic response.

C. Necessary conditions for stable biphasic response

The theory of monotone systems predicts that stable branches of steady states will be nondecreasing or nonincreasing depending on the net sign of the "input-output characteristic" of the system, while unstable branches may be decreasing or increasing, irrespective of the sign of the characteristic. These facts are well illustrated by the example of a genetic autoregulatory transcription network analyzed in [11]. In Fig. 3a of that paper, one can see four stable branches (drawn in solid blue lines) as well as four unstable branches of equilibria (drawn in dotted red lines); of the four unstable branches, three are decreasing functions of u.

To obtain necessary conditions for *stable* biphasic responses, we use Theorem 1 from [12], which concerns a system $\dot{\boldsymbol{x}} = \boldsymbol{F}(\boldsymbol{x}, u(t))$, initially at steady state, with piecewise continuous input $u(t)$ that is monotonic in time. It states that if all walks (without self-loops) from the input node[4] u to the output node x_j have the same sign, then $x_j(t)$ is monotonic in time. Moreover, suppose $u(t)$ is nondecreasing in time, then $x_j(t)$ is nondecreasing (respectively nonincreasing) if any walk from input to output is positive (respectively negative).

Theorem III.13. *Consider the input-output system* (1) *under assumption (A1), and let G be its J-graph. Let $\boldsymbol{x}^*(u)$ be a stable branch of steady states.*

1) *Suppose x_1 is the output. If there is no negative feedback loop in G that is reachable to and from the node x_1, then $x_1^*(u)$ is monotonic.*

[4]In [12], the control u is given its own node. In our context, for flow, this is equivalent to adding a node for u in the J-graph of (1); for activation/inhibition, C is the node for the control.

2) *Suppose x_j is the output where $j \neq 1$. If G neither has an incoherent feedforward loop from input to output, nor a negative feedback loop that is reachable from the input and to the output, then $x_j^*(u)$ is monotonic.*

Under the assumption stated above, the output cannot exhibit stable biphasic response.

Proof. We first show that the conditions listed imply that any walk from input to output has the same sign, and thus by [12, Theorem 1], the solution $x_j(t)$ monotonic in time.

(1) Let $\tilde{G}$ be the graph obtained by adding to G the node u and edge (u, x_1) with the appropriate sign (positive for flow and activation; negative for inhibition). There are two oppositely signed walks from u to x_1 in $\tilde{G}$ if and only if there is a closed walk W in G in the strongly connected component of x_1 such that W traverses a NFBL, the two walks being (u, x_1) and $(u, x_1) \cup W$. Thus, the hypothesis in 1 implies that $x_1(t)$ is nondecreasing (nonincreasing) if the sign of (u, x_1) is positive (negative) by [12, Theorem 1].

(2) If G does not have an I/O path, then the response x_j^* is independent of u by Theorem III.9, hence it cannot be biphasic. So suppose that G has an I/O path. Clearly an IFFL from x_1 to x_j, when joined with (u, x_1) constitute two walks with opposite signs. Similarly, a walk (with no self-loops) from x_1 to x_j that traverses a NFBL generate a different walk with the NFBL omitted; these are two walks with opposite signs. Conversely, any walk (with no self-loops) from u to x_j contains an I/O path, possibly with appendages. If any of the appendages are NFBLs, we are done. Otherwise, trimming away all such appendages leaves two paths from u to x_j of the same parity, i.e., any FFL must be coherent. Under the hypotheses in 2, by [12, Theorem 1] $x_j(t)$ is nondecreasing (nonincreasing) if any walk from u to x_j is positive (negative).

Next, we show that $x_j(t)$ being monotonic in time implies the steady state response $x_j^*(u)$ is monotonic. In what follows, we assume that any walk from u to x_j in $\tilde{G}$ is positive; the case where any walk is negative requires appropriate changes in signs and inequalities. The system (1) is $\dot{\boldsymbol{x}} = \boldsymbol{f}(\boldsymbol{x}) + \hat{\mathbf{e}}_1 g(u(t), x_1)$, where $u(t) = u_0 + \epsilon$ for all $t \geq 0$ and any fixed $\epsilon > 0$ such that $u_0 + \epsilon \in J$. Note that $\frac{\partial g}{\partial u} \geq 0$ in the cases of flow and activation, and $\frac{\partial g}{\partial u} \leq 0$ in the case of inhibition. Suppose the system is initially at $\boldsymbol{x}^*(u_0)$. Let $\boldsymbol{x}(t)$ be the solution, defined for all $t \geq 0$. Since $x_j(t)$ is monotonically nondecreasing, $x_j^*(u_0 + \epsilon) = \lim_{t \to \infty} x_j(t) \geq x_j^*(u_0)$, where the convergence to $x_j^*(u_0 + \epsilon)$ is guaranteed by (A1). So the C^1 steady state curve must have nondecreasing derivative at u_0. Since u_0 was arbitrary, we conclude that $\partial_u x_n^*(u) \geq 0$ for all $u \in J$. □

The implication diagram in the introduction is a corollary of Theorems III.8, III.9 and III.13.

Corollary III.14. *Consider the input-output system* (1) *under assumption (A1). Necessary conditions for stable biphasic response are,*

- *when x_1 is output, the existence of a positive feedback loop disjoint from the node x_1 and a negative feedback loop that is reachable to and from the node x_1;*
- *when x_j is output where $j \neq 1$, either (i) the existence of an incoherent feedforward loop from x_1 to x_j, or (ii) the existence of a positive feedback loop vertex-disjoint from some input-output path and a negative feedback loop that is reachable from x_1 and to x_j.*

IV. Application to immune T-cell activation

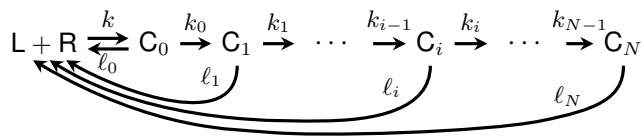

Fig. 5: Kinetic proofreading upstream of immune T-cell activation.

In this section, we study in full generality a model of immune T-cell activation. Following [1], our model consists of two parts. The first part is a network for kinetic proofreading (Fig. 5), whereby an antigen L binds to a T-cell receptor (TCR) R, and the resulting TCR complexes C_i can be at various stages of phosphorylation. The second half of the model is a downstream input-output system, where one or more of C_i's act as input to the species X_1. We give necessary conditions on the downstream network for when the output of this network could exhibit stable biphasic response.

In what follows, we let $L(t), R(t)$ denote the concentrations of L and R. Similarly, let $C_i(t)$ be the concentration of C_i, and $C_T(t) = \sum_{j=0}^{N} C_i(t)$. Where there is no ambiguity, we drop the explicit dependence on t. The system has two conservation laws: $L_T = L + C_T$ and $R_T = R + C_T$, with $L_T, R_T > 0$.

Let the kinetic proofreading network in Fig. 5 evolve according to $\dot{\boldsymbol{z}} = \boldsymbol{F}(\boldsymbol{z}; L_T)$ under mass-action kinetics, where $\boldsymbol{z} = (L, R, C_0, \ldots, C_N)^\top$. The form of $\boldsymbol{F}(\boldsymbol{z}; L_T)$ is shown in (E9) of Appendix E. This system has a globally attracting steady state within its stoichiometric compatibility class for any $L_T, R_T > 0$ [13]. The steady state response $C_i^*(L_T)$ is monotonically increasing. In fact $C_i^* = A_i C_T^*$, where we derive in Appendix E.1 an analytical expression for C_T^*:

$$\frac{L_T + R_T + \frac{A}{k}}{2} - \sqrt{\left(\frac{L_T + R_T + \frac{A}{k}}{2}\right)^2 - L_T R_T}, \tag{5}$$

with constants $A_i, A > 0$. Appendix E.2 contains a proof that $\frac{\partial C_i^*}{\partial L_T} > 0$ for all $L_T > 0$.

A. Necessary conditions for stable biphasic response in immune T-cell activation

Inspired by [1], we consider a system where one or more of the TCR complexes C_i either all activate or all inhibit X_1. The full system has the form

$$\begin{aligned} \dot{\boldsymbol{z}} &= \boldsymbol{F}(\boldsymbol{z}; L_T) \\ \dot{\boldsymbol{x}} &= \boldsymbol{f}(\boldsymbol{x}) + \hat{\mathbf{e}}_1 \tilde{g}(\boldsymbol{z}, x_1), \end{aligned} \tag{6}$$

where $\tilde{g}(\boldsymbol{z}, x_1)$ is either

$$k_{\text{on}}(x_T - x_1) - k_{\text{off}} x_1 + \sum_{i \in \Lambda} k_i C_i (x_T - x_1)$$

in the case of activation, or in the case of inhibition

$$k_{\text{on}}(x_T - x_1) - k_{\text{off}} x_1 - \sum_{i \in \Lambda} k_i C_i x_1,$$

for some $\emptyset \neq \Lambda \subseteq \{0, 1, \ldots, N\}$. Let $\boldsymbol{f} = (f_1, \ldots, f_n)^\top$. We make the same assumptions as in Section III: the entries of $\frac{\partial \boldsymbol{f}}{\partial \boldsymbol{x}}$ are constant in sign, the diagonals are negative, and (6) satisfies (A1).

Theorem IV.1. *Consider* (6) *with activation (respectively inhibition). Let* $(\boldsymbol{z}^*(L_T), \boldsymbol{x}^*(L_T))$ *be a stable branch of steady states for* L_T *in some interval* $J \subset \mathbb{R}_>$. *Let* G *be the J-graph of* $\frac{\partial \boldsymbol{f}}{\partial \boldsymbol{x}}$. *Suppose* $x_j^*(L_T)$ *is stable biphasic.*

1) *If* $j = 1$, *then* G *has a positive feedback loop and a negative feedback loop.*
2) *If* $j \neq 1$, *then* G *either has an incoherent feedforward loop, or it has a positive feedback loop and a negative feedback loop.*

Proof. Since $\boldsymbol{z}^*(L_T)$ is globally stable for each $L_T > 0$, we are interested only in the downstream system. Consider an alternative system $\dot{\boldsymbol{x}} = \boldsymbol{f}(\boldsymbol{x}) + \hat{\mathbf{e}}_1 g(C_T^*, x_1)$ where $g(C_T^*, x_1) - [k_{\text{on}}(x_T - x_1) - k_{\text{off}} x_1]$ is $K C_T^*(x_T - x_1)$ in the case of activation, and $-K C_T^* x_1$ in the case of inhibition, where $K = \sum_{i \in \Lambda} k_i A_i > 0$. The original

ODEs for $\boldsymbol{x}$ and this alternative system share $\boldsymbol{x}^*(L_T)$ as a stable branch of steady states. The alternative system is precisely of the form (1), but where the activating/inhibiting "species" C_T is already at steady state. Applying the contrapositive of Theorem III.13 to this alternative system gives us the result we desire. □

V. Discussion

We were initially motivated to provide a rigorous proof for the claim in [1]: that IFFL is necessary for what we now call stable biphasic response. Against this claim, we gave counterexamples (e.g., Example III.11), which were not among the 58'905 networks computationally explored in [1]. Instead we proved a weaker version: that either an IFFL must exist, or both a PFBL and a NFBL must exist.

Our results are phrased for systems with one control and one input variable, but as Theorem IV.1 shows, there are easy extensions, such as when the different controls are all scalar multiples of a function. Furthermore, if a control u affects two or more variables, we can redefine u as a variable, and formally introduce a new control v, i.e., $x_0 := u$, $\dot{x}_0 = -x_0 + v$ where $x_0(0) = v$. Then our results hold for the extended system $(x_0, \boldsymbol{x})$. Clearly in this case, the J-graph should include x_0 as a variable node. See Appendix F for details.

References

[1] M. Lever, H.-S. Lim, P. Kruger, J. Nguyen, N. Trendel, E. Abu-Shah, P. K. Maini, P. A. Van Der Merwe, and O. Dushek, "Architecture of a minimal signaling pathway explains the T-cell response to a 1 million-fold variation in antigen affinity and dose," *Proceedings of the National Academy of Sciences*, vol. 113, no. 43, 2016.

[2] D. Kim, Y.-K. Kwon, and K.-H. Cho, "The biphasic behavior of incoherent feed-forward loops in biomolecular regulatory networks," *BioEssays*, vol. 30, no. 11-12, pp. 1204–1211, 2008.

[3] E. D. Sontag, "Remarks on feedforward circuits, adaptation, and pulse memory," *IET Systems Biology*, vol. 4, no. 1, pp. 39–51, 2010.

[4] D. Angeli and E. Sontag, "Monotone control systems," *IEEE Transactions on Automatic Control*, vol. 48, no. 10, pp. 1684–1698, 2003, Errata at http://sontaglab.org/FTPDIR/angeli-sontag-monotone-TAC03-typos.txt.

[5] D. Angeli and E. D. Sontag, "Behavior of responses of monotone and sign-definite systems," in *Mathematical System Theory - Festschrift in Honor of Uwe Helmke on the Occasion of His Sixtieth Birthday*, K. Hüper and J. Trumpf, Eds. CreateSpace, 2013, pp. 51–64.

[6] M. Banaji, "Graph-theoretic conditions for injectivity of functions on rectangular domains," *Journal of Mathematical Analysis and Applications*, vol. 370, no. 1, pp. 302–311, 2010.

[7] C. Soulé, "Graphic requirements for multistationarity," *Complexus*, vol. 1, no. 3, pp. 123–133, 2003.

[8] M. Golubitsky and I. Stewart, "Homeostasis, singularities, and networks," *Journal of Mathematical Biology*, vol. 74, no. 1-2, pp. 387–407, 2017.

[9] O. Shoval, U. Alon, and E. Sontag, "Symmetry invariance for adapting biological systems," *SIAM Journal on Applied Dynamical Systems*, vol. 10, no. 3, pp. 857–886, 2011.

[10] E. D. Sontag, "Bell-shaped dose response for a system with no IFFLs," *bioRxiv 2020.11.17.387605*, 2020. [Online]. Available: https://www.biorxiv.org/content/early/2020/11/20/2020.11.17.387605

[11] G. Enciso and E. Sontag, "Monotone bifurcation graphs," *Journal of Biological Dynamics*, vol. 2, pp. 121–139, 2008.

[12] J. A. Ascensao, P. Datta, B. Hancioglu, E. Sontag, M. L. Gennaro, and O. A. Igoshin, "Non-monotonic response to monotonic stimulus: Regulation of glyoxylate shunt gene-expression dynamics in Mycobacterium tuberculosis," *PLOS Computational Biology*, vol. 12, no. 2, p. e1004741, 2016.

[13] E. D. Sontag, "Structure and stability of certain chemical networks and applications to the kinetic proofreading model of T-cell receptor signal transduction," *IEEE Transactions on Automatic Control*, vol. 46, no. 7, pp. 1028–1047, 2001.

APPENDIX

A. Example illustrating the lemmas in Section III-A

We demonstrate by this example how the decorated edge from activation (respectively inhibition) is a bona fide positive (respectively negative) edge of the J-graph of a reduced Jacobian matrix. This is the content of Lemma III.5. Here we focus on the case of activation.

Consider the reaction network $\mathsf{0} \to \mathsf{Y} \rightleftharpoons \mathsf{X}$, where X is also activated by some external species C. Let I denote the concentration of the inactive form of X. Under mass-action kinetics, the dynamics of this system on $\mathbb{R}^4_{\geq}$ is governed by

$$\begin{aligned} \dot{C} &= h(C) \\ \dot{I} &= k_{\text{off}}x - k_{\text{on}}I - k_4CI \\ \dot{x} &= k_2y - k_3x - k_{\text{off}}x + k_{\text{on}}I + k_4CI \\ \dot{y} &= -k_2y + k_3x + k_1 \end{aligned} \tag{A1}$$

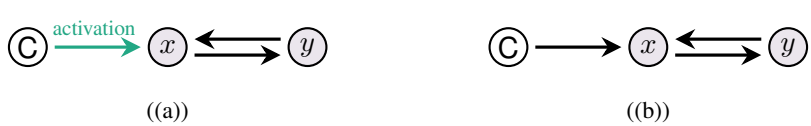

with the conservation law $x + I = x_T$, where $x_T, k_{\text{on}}, k_{\text{off}}, k_1, k_2, k_3, k_4 > 0$ are constants. The J-graph of this input system is shown in Fig. A1(a). The reduced system after eliminating I is

$$\begin{aligned} \dot{C} &= h(C) \\ \dot{x} &= k_2y - k_3x - k_{\text{off}}x + (k_{\text{on}} + k_4C)(x_T - x) \\ \dot{y} &= -k_2y + k_3x + k_1, \end{aligned}$$

whose Jacobian matrix is

$$\mathbf{J} = \left(\begin{array}{c|cc} h'(C) & 0 & 0 \\ \hline k_4(x_T - x) & -(k_3 + k_{\text{off}} + k_{\text{on}} + k_4C) & k_2 \\ 0 & k_3 & -k_2 \end{array}\right).$$

Since $k_4(x_T - x) > 0$ unless $x = x_T$, the J-graph of $\mathbf{J}$, i.e., after eliminating I, is the one in Fig. A1(b), which is essentially the one in Fig. A1(a) by ignoring the colour and the text "activation". Note also if one is uninterested in C, then the J-graph of the lower-right 2×2 corner of $\mathbf{J}$ is a subgraph of the one in Fig. A1(b), namely just the PFBL between x and y.

((a)) ((b))

Fig. A1: (a) The J-graph of the input-output system (A1), where X is activated by some external species C. (b) The J-graph of the reduced system after eliminating the variable I, which is essentially the one in (a) ignoring the decoration on the activation edge.

B. An example where multiple edges represent activation or inhibition

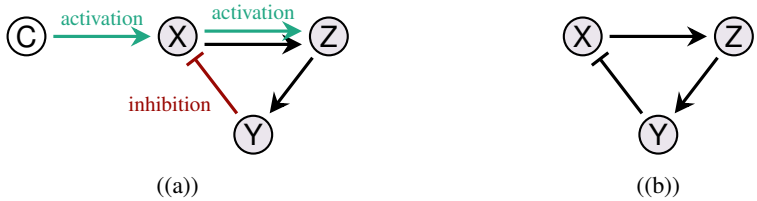

We claimed in Section III-A that we need not restrict ourselves to activation/inhibition by some *external* species. Although phrasing this in general is messy, we show by way of an example how this works in practice.

Fig. B2: J-graph of a system with multiple activation/inhibition processes. All decorated edges can be viewed as bona fide edges of the J-graph of the reduced system.

For this example, assume we have the reactions listed in (B2)

$$\begin{tikzcd} \mathsf{X} \arrow[r, "k_1"] \arrow[dr, shift left, "k_3"] & \mathsf{Z} \arrow[r, "k_2"] \arrow[d, "k_5"] & \mathsf{Y} \arrow[dl, "k_6"] \\ & 0 \arrow[ul, shift left, "k_4"] & \end{tikzcd} \tag{B2}$$

in addition to the activation and inhibition processes specified in Fig. B2(a), i.e., X activates Z, Y inhibits X, and C activates X. Altogether, the reactions under consideration are those in (B2) (where only the active forms are involved) as well as

$$\begin{aligned} &\mathsf{X}_{\text{inact}} \underset{k^{\mathsf{X}}_{\text{off}}}{\overset{k^{\mathsf{X}}_{\text{on}}}{\rightleftharpoons}} \mathsf{X} && \mathsf{C} + \mathsf{X}_{\text{inact}} \xrightarrow{\lambda_1} \mathsf{C} + \mathsf{X} \\ & && \mathsf{Y} + \mathsf{X} \xrightarrow{\mu} \mathsf{Y} + \mathsf{X}_{\text{inact}} \\ &\mathsf{Z}_{\text{inact}} \underset{k^{\mathsf{Z}}_{\text{off}}}{\overset{k^{\mathsf{Z}}_{\text{on}}}{\rightleftharpoons}} \mathsf{Z}. && \mathsf{X} + \mathsf{Z}_{\text{inact}} \xrightarrow{\lambda_2} \mathsf{X} + \mathsf{Z} \end{aligned} \tag{B3}$$

Under mass-action kinetics, the governing system is

$$\begin{aligned} \dot{x}_I &= -k^{\mathsf{X}}_{\text{on}} x_I + k^{\mathsf{X}}_{\text{off}} x - \lambda_1 C x_I + \mu x y \\ \dot{z}_I &= -k^{\mathsf{Z}}_{\text{on}} z_I + k^{\mathsf{Z}}_{\text{off}} z - \lambda_2 x z_I \\ \dot{x} &= -k_1 x - k_3 x + k_4 + k^{\mathsf{X}}_{\text{on}} x_I - k^{\mathsf{X}}_{\text{off}} x + \lambda_1 C x_I - \mu x y \\ \dot{y} &= k_2 z - k_6 y \\ \dot{z} &= k_1 x - k_2 z - k_5 z + k^{\mathsf{Z}}_{\text{on}} z_I - k^{\mathsf{Z}}_{\text{off}} z + \lambda_2 x z_I, \end{aligned}$$

with the conservation laws $x + x_I = X_T$ and $z + z_I = Z_T$. Eliminating x_I, z_I, we arrive at the reduced system

$$\begin{pmatrix} \dot{x} \\ \dot{y} \\ \dot{z} \end{pmatrix} = \begin{pmatrix} -k_1 x - k_3 x + k_4 \\ k_2 z - k_6 y \\ k_1 x - k_2 z - k_5 z \end{pmatrix} + \begin{pmatrix} k^{\mathsf{X}}_{\text{on}}(X_T - x) - k^{\mathsf{X}}_{\text{off}} x + \lambda_1 C (X_T - x) - \mu x y \\ 0 \\ k^{\mathsf{Z}}_{\text{on}}(Z_T - z) - k^{\mathsf{Z}}_{\text{off}} z + \lambda_2 x (Z_T - z) \end{pmatrix}.$$

A simple calculation shows us that the Jacobian matrix of this new system is

$$\begin{pmatrix} -(k_1 + k_3) - (k^{\mathsf{X}}_{\text{on}} + k^{\mathsf{X}}_{\text{off}} + \mu y + \lambda_1 C) & -\mu x & 0 \\ 0 & -k_6 & k_2 \\ k_1 + \lambda_2 (Z_T - z) & 0 & -(k_2 + k_5) - (k^{\mathsf{Z}}_{\text{on}} + k^{\mathsf{Z}}_{\text{off}} + \lambda_2 x) \end{pmatrix}.$$

Its J-graph can be seen as in Fig. B2(b), which is the same as the graph in Fig. B2(a) by ignoring the colors and text decorating the activation and inhibition edges (and ignoring the external species C).

C. Details of Example III.11

This example first appeared in [10], which also contains its derivation.

A small technical issue is that the saturation σ in the system (3), while a (globally) Lipschitz function (insuring unique and everywhere defined solutions of the ODE) is not differentiable at those states for which either x_1 or x_2 equals exactly 0.8 or 1.2, which happens only a set of measure zero. Thus the Jacobian is not well-defined at every state in the classical sense. However, it is well-defined in the sense of non-smooth analysis, and in any event the signs of interactions reflect the increasing or decreasing influence of each variable on each other variable, and this can be defined with no need to take derivatives. The saturation function σ could be replaced by an approximating differentiable function, but use of σ makes calculations somewhat simpler.

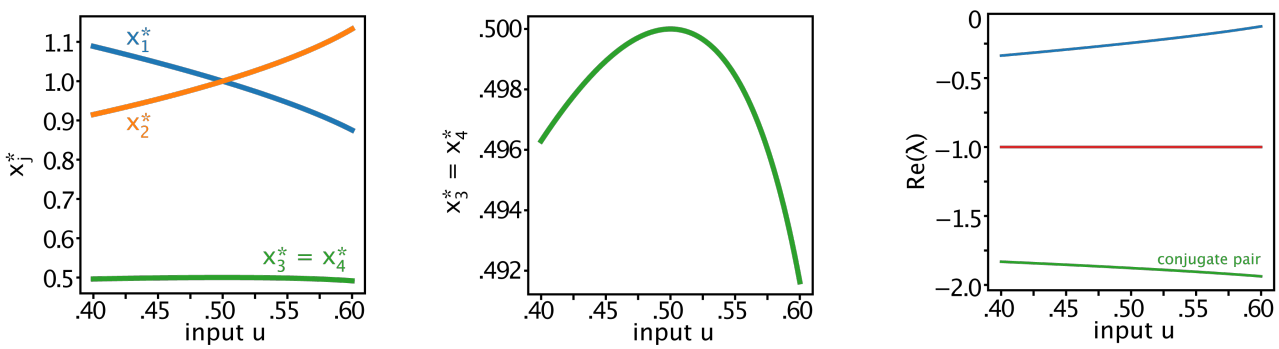

Fig. C3 shows the steady state response curves for all variables, as well as the eigenvalues along the steady state curve, indicating asymptotic stability. Fig. C3(b), of course, shows stable biphasic response of x_3 and x_4. Global stability was indicated by simulations with random initial conditions.

((a)) ((b)) ((c))

Fig. C3: (a) Steady state curves of Example III.11. (b) $x_3^* = x_4^*$ exhibit biphasic responses. (c) Real parts of eigenvalues, demonstrating that the response is stable biphasic.

1) **Existence and uniqueness of steady state:** We show that for each $u \in [0.4, 0.6]$, there exists a unique positive steady state. For example, one can easily check that for $u_0 = 0.5$, the point $(1, 1, 0.5, 0.5)$ is a steady state for Example III.11. More generally, from $\dot{x}_4 = 0$, we know that $x_4 = x_3$ at steady state. From $\dot{x}_1 = 0$, we have

$$x_1 = e^{1-\sigma(x_2)}. \tag{C4}$$

Solving $\dot{x}_3 = 0$ for x_3, and using (C4) so that $\left(e^{(1-\sigma(x_2))}\right)^2 = x_1^2$, we obtain

$$x_3 = x_4 = \frac{x_1^2}{4} + \frac{u}{2}. \tag{C5}$$

Finally, we set $\dot{x}_2 = 0$, substituting the above x_3, to obtain an equation relating x_1, x_2, and u:

$$\frac{e^{2(1-\sigma(x_1))}}{2} - x_2 + \frac{u}{2} + \frac{x_1^2}{4} = 0.$$

This equation is equivalent to

$$u = U(x_1, x_2) := -\frac{x_1^2}{2} + 2x_2 - e^{2(1-\sigma(x_1))}. \tag{C6}$$

Now we will show that, for each $u \in [0.4, 0.6]$, there is a unique solution (x_1, x_2) for $U(x_1, x_2) = u$, and, moreover, $x_1 \in [0.8, 1.2]$ and $x_2 \in [0.8, 1.2]$, i.e., in the non-saturation regime, case (1A) below. We do this by analyzing various cases.

Case 1: $0.8 \leq x_2 \leq 1.2$**.** In this case, (C4) gives $x_2 = 1 - \ln x_1$, so

$$U(x_1, x_2) = -\frac{x_1^2}{2} + 2 - 2\ln x_1 - e^{2(1-\sigma(x_1))}. \tag{C7}$$

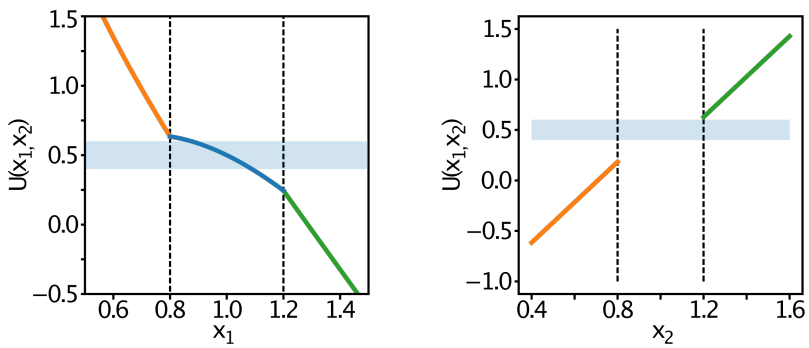

For $0.8 \leq x_1 \leq 1.2$, the above expression is $U(x_1, 1 - \ln x_1) = -\frac{x_1^2}{2} + 2 - 2\ln x_1 - e^{2(1-x_1)}$, a plot of which is shown in Fig. C4(a), middle, blue segment. This is a decreasing function on the interval $x_1 \in [0.8, 1.2]$. For each $u \in [0.4, 0.6]$, there exists a unique $x_1 \in [0.8, 1.2]$ solving (C6); see the shaded blue band in Fig. C4(a). This also returns $x_2 = 1 - \ln x_1$, and x_3, x_4 via (C5).

If instead, $x_1 < 0.8$, then $U(x_1, 1 - \ln x_1) = -\frac{x_1^2}{2} + 2 - 2\ln x_1 - e^{0.4}$, which is decreasing on $x_1 \in [0, 0.8]$ with minimum value of $U \approx 0.63$ (Fig. C4(a), left, orange segment). Finally, if $x_1 > 1.2$, then $U(x_1, 1 - \ln x_1) = -\frac{x_1^2}{2} + 2 - 2\ln x_1 - e^{-0.4}$, which is decreasing on $x_1 \in [1.2, \infty)$, with maximum value of $U \approx 0.245$ (Fig. C4(a), right, green segment). So (C6) has no corresponding solution for which $x_1 < 0.8$ or $x_1 > 1.2$.

((a)) ((b))

Fig. C4: Graph of (C6) in different cases. (a) $U(x_1, x_2)$ when $0.8 \leq x_2 \leq 1.2$ (case 1), as given by (C7). (b) $U(x_1, x_2)$ when $x_2 < 0.8$ (case 2), and when $x_2 > 1.2$ (case 3). Shaded region is the range $[0.4, 0.6]$ in which u lies. Solution exists only when $0.8 \leq x_1, x_2 \leq 1.2$.

Case 2: $x_2 < 0.8$**.** In this case, (C4) gives $x_1 = e^{0.2} \approx 1.22$, and $\sigma(x_1) = 1.2$. Then (C6) with

$$U(x_1, x_2) = -\frac{e^{0.4}}{2} + 2x_2 - e^{-0.4}$$

has no solution for $x_2 < 0.8$, since $U(x_1, x_2) < 0.19$ (Fig. C4(b), left, orange segment).

Case 3: $1.2 < x_2$**.** In this case, (C4) gives $x_1 = e^{-0.2} \approx 0.81$, and $\sigma(x_1) = x_1$. Then (C6) with

$$U(x_1, x_2) = -\frac{e^{-0.4}}{2} + 2x_2 - e^{2(1-e^{-0.2})}$$

has no solution for $x_2 > 1.2$, since $U(x_1, x_2) > 0.62$ (Fig. C4(b), right, green segment).

We conclude that steady states are unique, and occur only when $0.8 \leq x_1, x_2 \leq 1.2$, when neither variable is saturated. In this case, we solve (C6) numerically to get $x_1 = x_1^*(u)$ for each constant input u in the interval $[0.4, 0.6]$ and back substitute to obtain the remaining variables, obtaining the steady state curve $\boldsymbol{x}^*(u)$ in Fig. C3(a).

2) **Stability of steady state response curve:** It is not difficult to see that, along the steady state curve, the Jacobian matrix of (3) is

$$\mathbf{J} = \begin{pmatrix} -1 & -C & 0 & 0 \\ -e^{2(1-C)} & -1 & 1 & 0 \\ 0 & -C^2 & -2 & 1 \\ 0 & 0 & 0 & -1 \end{pmatrix},$$

where $C := e^{1-x_2^*} > 0$. Its J-graph is the one in Fig. 3(a). The real part of the eigenvalues of $\mathbf{J}$ (Fig. C3(c)) is always negative, showing asymptotic stability. Simulations from random initial states indicate that the state $\boldsymbol{x}^*(u)$ for $u \in [0.4, 0.6]$ is globally asymptotically stable.

D. Details of Example III.12

Example III.12 is generated by the reactions

$$\begin{tikzcd}
0 \arrow[r, "u"] & \mathsf{X}_1 \arrow[r, "1"] \arrow[d, "1"] & \mathsf{X}_2 & \\
 & \mathsf{X}_4 \arrow[ul, "1"] & \mathsf{X}_3 \arrow[l, "3/4"] \arrow[u, "1"] & 2\mathsf{X}_2 \arrow[l, "1"] \\
 & 2\mathsf{X}_3 \arrow[r, "1/4"] & 2\mathsf{X}_3 + \mathsf{X}_2 &
\end{tikzcd}$$

which under mass-action kinetics, is governed by (4). Its Jacobian matrix is

$$\mathbf{J} = \begin{pmatrix} -2 & 0 & 0 & 0 \\ 1 & -4x_2 & 1 + x_3/2 & 0 \\ 0 & 2x_2 & -7/4 & 0 \\ 1 & 0 & 3/4 & -1 \end{pmatrix}.$$

We can solve for the non-negative steady states, or check that

$$\begin{aligned} x_1^*(u) &= \frac{u}{2}, \\ x_2^*(u) &= \frac{\sqrt{7}}{2}\sqrt{5 \pm \sqrt{25 - 2u}}, \\ x_3^*(u) &= 5 \pm \sqrt{25 - 2u}, \\ x_4^*(u) &= \frac{u}{2} + \frac{15}{4} \pm \frac{3}{4}\sqrt{25 - 2u} \end{aligned} \tag{D8}$$

are two branches of steady states.

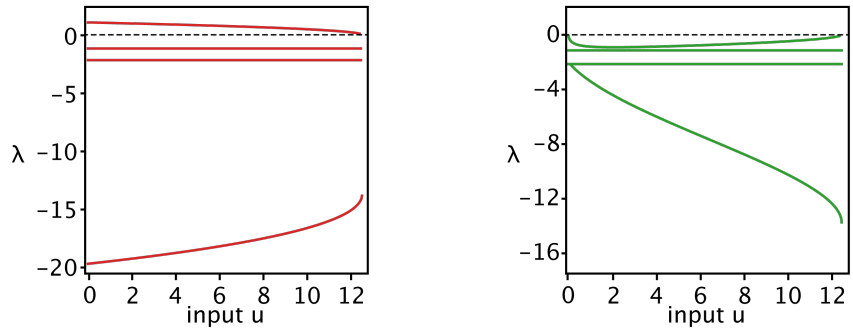

Using Mathematica or other tools, we can compute the eigenvalues along the steady state curves. Fig. D5 are the plots of the eigenvalues.

((a)) ((b))

Fig. D5: Eigenvalues along the steady state curves (D8). (a) Corresponding to the unstable branch in Fig. 4, and (b) the stable branch.

1) **Derivation of steady state:** For completeness, we derive the expression (D8) for the steady state curve for the system (4). Substituting $x_1 = u/2$ from $\dot{x}_1 = 0$ and $x_2^2 = 7x_3/4$ from $\dot{x}_3 = 0$ into $\dot{x}_2 = 0$, we see that

$$\frac{u}{2} + x_3 - \frac{7}{2}x_3 + \frac{x_3^2}{4} = 0,$$

which we rescale and then solve using the quadratic formula

$$x_3 = \frac{10 \pm \sqrt{100 - 8u}}{2} = 5 \pm \sqrt{25 - 2u}.$$

Then

$$x_2 = \frac{\sqrt{7}}{2}\sqrt{5 \pm \sqrt{25 - 2u}}.$$

Finally from $\dot{x}_4 = 0$, we have

$$x_4 = \frac{u}{2} + \frac{15}{4} \pm \frac{3}{4}\sqrt{25 - 2u}.$$

2) **Expressions for the eigenvalues along steady state curve:** Plotted in Fig. D5(a) are the eigenvalues of the (unstable) branch $x_4^*(u) = \frac{3}{4}\left(\frac{2u}{3} + 5 + \sqrt{25 - 2u}\right)$:

$$\lambda_1 = -2$$

$$\lambda_2 = -1$$

$$\lambda_3 = \frac{1}{8}\Bigg(-\sqrt{49 - 48\sqrt{7}\sqrt{5 + \sqrt{25 - 2u}} + 448(5 + \sqrt{25 - 2u}) + 32\sqrt{7}(5 + \sqrt{25 - 2u})^{3/2}} - 8\sqrt{7}\sqrt{5 + \sqrt{25 - 2u}} - 7\Bigg)$$

$$\lambda_4 = \frac{1}{8}\Bigg(\sqrt{49 - 48\sqrt{7}\sqrt{5 + \sqrt{25 - 2u}} + 448(5 + \sqrt{25 - 2u}) + 32\sqrt{7}(5 + \sqrt{25 - 2u})^{3/2}} - 8\sqrt{7}\sqrt{5 + \sqrt{25 - 2u}} - 7\Bigg).$$

Plotted in Fig. D5(b) are the eigenvalues of the (stable) branch $x_4^*(u) = \frac{3}{4}\left(\frac{2u}{3} + 5 - \sqrt{25-2u}\right)$:

$$\begin{aligned}
\lambda_1 &= -2 \\
\lambda_2 &= -1 \\
\lambda_3 &= \frac{1}{8}\Bigg(-\sqrt{49 - 48\sqrt{7}\sqrt{5-\sqrt{25-2u}} + 448(5-\sqrt{25-2u}) + 32\sqrt{7}(5-\sqrt{25-2u})^{3/2}} \\
&\qquad - 8\sqrt{7}\sqrt{5-\sqrt{25-2u}} - 7\Bigg) \\
\lambda_4 &= \frac{1}{8}\Bigg(\sqrt{49 - 48\sqrt{7}\sqrt{5-\sqrt{25-2u}} + 448(5-\sqrt{25-2u}) + 32\sqrt{7}(5-\sqrt{25-2u})^{3/2}} \\
&\qquad - 8\sqrt{7}\sqrt{5-\sqrt{25-2u}} - 7\Bigg).
\end{aligned}$$

These expressions were obtained using Mathematica.

E. Dynamics of the core kinetic proofreading network

Under mass-action kinetics, the system governing the dynamics of the core network (Fig. 5) is

$$\begin{aligned}
\frac{dL}{dt} &= -kLR + \ell_0 C_0 + \ell_1 C_1 + \cdots + \ell_N C_N \\
\frac{dR}{dt} &= -kLR + \ell_0 C_0 + \ell_1 C_1 + \cdots + \ell_N C_N \\
\frac{dC_0}{dt} &= kLR - (k_0 + \ell_0) C_0 \\
&\vdots \\
\frac{dC_i}{dt} &= k_{i-1} C_{i-1} - (k_i + \ell_i) C_i, \qquad \text{for } i = 1, 2, \ldots, N-1 \\
&\vdots \\
\frac{dC_N}{dt} &= k_{N-1} C_{N-1} - \ell_N C_N,
\end{aligned} \tag{E9}$$

where $C_T \coloneqq \sum_{i=0}^{N} C_i$, $L_T = L + C_T$, and $R_T = R + C_T$.

1) **Analytical expression for the steady states of TCR complexes:** We claimed in Section IV that $C_i^* = A_i C_T^*$ and

$$C_T^* = \frac{L_T + R_T + \frac{A}{k}}{2} - \sqrt{\left(\frac{L_T + R_T + \frac{A}{k}}{2}\right)^2 - L_T R_T},$$

where the constants L_T, R_T, A, k are positive. We derive the above expression by following the idea in [1].

Suppose the system is at steady state. We drop the asterisk to simplify notation. We have

$$\begin{aligned}
C_{N-1} &= \frac{\ell_N}{k_{N-1}} C_N, \\
C_{i-1} &= \frac{k_i + \ell_i}{k_{i-1}} C_i, \quad \text{for } i = 2, \ldots, N-1, \\
C_0 &= \frac{k_1 + \ell_1}{k_0} C_1, \\
kLR &= (\ell_0 + k_0) C_0 = \sum_{j=0}^{N} \ell_j C_j.
\end{aligned}$$

Note that the equations involving C_i can be calculated recursively:

$$\begin{aligned}
& C_0 = \frac{k_1 + \ell_1}{k_0} C_1, \quad C_1 = \frac{k_2 + \ell_2}{k_1} C_2, \quad \cdots \\
\implies \quad & C_0 = \frac{k_1 + \ell_1}{k_0} \frac{k_2 + \ell_2}{k_1} C_2, \quad \cdots
\end{aligned}$$

resulting in the relations

$$\begin{aligned}
C_{N-1} &= \frac{\ell_N}{k_{N-1}} C_N, \\
C_i &= \frac{\ell_N \prod_{j=i+1}^{N-1} (k_j + \ell_j)}{\prod_{j=i}^{N-1} k_j} C_N, \quad \text{for } i = 1, 2, \ldots, N-2 \\
C_1 &= \frac{\ell_N \prod_{j=2}^{N-1} (k_j + \ell_j)}{\prod_{j=1}^{N-1} k_j} C_N = \frac{(k_2 + \ell_2)(k_3 + \ell_3) \cdots (k_{N-1} + \ell_{N-1}) \ell_N}{k_1 k_2 \cdots k_{N-1}} C_N \\
C_0 &= \frac{(k_1 + \ell_1)(k_2 + \ell_2) \cdots (k_{N-1} + \ell_{N-1}) \ell_N}{k_0 k_1 k_2 \cdots k_{N-1}} C_N.
\end{aligned}$$

For simplicity, we will denote the above as $C_i = a_i C_N$, where $a_i > 0$ is the appropriate product.

Now consider the definition of C_T, and substitute for $C_j = a_j C_N$:

$$C_T = C_0 + C_1 + \cdots + C_N = (a_0 + a_1 + \cdots + a_{N-1} + a_N) C_N,$$

where $a_N = 1$. This means that ,

$$\begin{aligned}
C_N &= \frac{1}{\sum_{j=0}^{N} a_j} C_T =: A_N C_T, \\
C_i &= \frac{a_i}{\sum_{j=0}^{N} a_j} C_T =: A_i C_T, \quad \forall i = 0, 1, 2, \ldots, N-1.
\end{aligned}$$

Next, we have the conservation laws $L_T = L + C_T$, and $R_T = R + C_T$, so

$$LR = (L_T - C_T)(R_T - C_T) = C_T^2 - C_T(L_T + R_T) + L_T R_T.$$

On one hand, substituting the expression for C_i, we see that

$$kLR = \sum_{i=0}^{N} \ell_i C_i = \sum_{i=0}^{N} \frac{a_i \ell_i}{\sum_{j=0}^{N} a_j} C_T =: A C_T.$$

On the other hand, this is equal to $k(C_T^2 - C_T(L_T + R_T) + L_T R_T)$. Thus,

$$C_T^2 - C_T(L_T + R_T + A/k) + L_T R_T = 0.$$

By the quadratic formula,

$$C_T = \frac{L_T + R_T + A/k}{2} - \sqrt{\left(\frac{L_T + R_T + A/k}{2}\right)^2 - L_T R_T}, \tag{E10}$$

where the positive root is rejected because $C_T \leq \min\{L_T, R_T\}$.

2) **Monotonic dependence on total antigen at steady state:** To show that $\frac{\partial C_T}{\partial L_T} > 0$ for all $L_T > 0$, it suffices to show that the function $g(x) = \frac{x+a+b}{2} - \frac{1}{2}\sqrt{(x+a+b)^2 - 4ax}$ has positive derivative for all $x > 0$. This is a simple calculation, as $g'(x) = \frac{1}{2} - \frac{2(x+a+b)-4a}{4\sqrt{(x+a+b)^2-4ax}}$. Thus, $g'(x) > 0$ if and only if

$$\begin{aligned}
& \sqrt{(x+a+b)^2 - 4ax} &> & (x+a+b) - 2a \\
\iff \quad & (x+a+b)^2 - 4ax &> & (x-a+b)^2 \\
\iff \quad & (x+b)^2 + a^2 + 2a(x+b) - 4ax &> & (x+b)^2 + a^2 - 2a(x+b) \\
\iff \quad & -2ax + 2ab &> & -2ax - 2ab,
\end{aligned}$$

which is clearly true. Thus $\frac{\partial C_T}{\partial L_T} > 0$ holds.

F. System with multiple inputs

Here we give in detail how to extend our results to a system with multiple inputs. We take an abstract system with 3 variables, in which 2 of them are influenced by u. Consider the system

$$\begin{aligned}
\dot{x}_1 &= f_1(\boldsymbol{x}) + u \\
\dot{x}_2 &= f_2(\boldsymbol{x}) + u \\
\dot{x}_3 &= f_3(\boldsymbol{x}),
\end{aligned} \tag{F11}$$

where we assume $\frac{\partial f_i}{\partial x_i} < 0$ for each i. We define an extended system by treating u as a variable x_0, resulting in the system with control v:

$$\begin{aligned}
\dot{x}_0 &= -x_0 + v, \qquad x_0(0) = v \\
\dot{x}_1 &= f_1(\boldsymbol{x}) + x_0 \\
\dot{x}_2 &= f_2(\boldsymbol{x}) + x_0 \\
\dot{x}_3 &= f_3(\boldsymbol{x}).
\end{aligned} \tag{F12}$$

Then along a steady state curve $(x_0(v), \boldsymbol{x}^*(v))$, which we assume it exists, we can implicitly differentiate with respect to v and obtain

$$\begin{pmatrix} -1 \\ 0 \\ 0 \\ 0 \end{pmatrix} = \begin{pmatrix} -1 & 0 & 0 & 0 \\ 1 & \partial_1 f_1 & \partial_2 f_1 & \partial_3 f_1 \\ 1 & \partial_1 f_2 & \partial_2 f_2 & \partial_3 f_2 \\ 0 & \partial_1 f_3 & \partial_2 f_3 & \partial_3 f_3 \end{pmatrix} \begin{pmatrix} \partial_v x_0^* \\ \partial_v x_1^* \\ \partial_v x_2^* \\ \partial_v x_3^* \end{pmatrix}.$$

Let $\mathbf{J}$ be the matrix above. Then Cramer's rule tells us that for $j = 1, 2, 3$,

$$\partial_v x_j^* = \frac{(-1)^{j+1}\mathbf{J}[\hat{1}, \widehat{j+1}]}{\det \mathbf{J}}.$$

Note that $\mathbf{J}$ is *not* $\frac{\partial \boldsymbol{f}}{\partial \boldsymbol{x}}$, but contains it as a submatrix.

From (F12), clearly $x_0(t) = v$ for all $t \geq 0$. So for $j = 1, 2, 3$, the derivative of x_j^* with respect to v in (F12) is equal to the derivative of x_j^* with respect to u in (F11), where the values of u and v are chosen to be the same constant.

1) **An example with multiple inputs:** As a concrete example, consider the system with output z

$$\begin{aligned} \dot{x} &= -x + u \\ \dot{y} &= -y + u \\ \dot{z} &= -z + x - y^2 z. \end{aligned} \tag{F13}$$

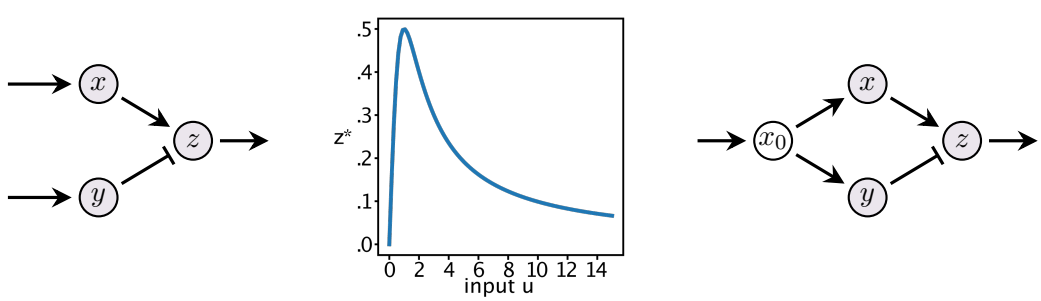

The J-graph of this system is shown in Fig. F6(a), since its Jacobian matrix is

$$\begin{pmatrix} -1 & 0 & 0 \\ 0 & -1 & 0 \\ 1 & -2yz & -1-y^2 \end{pmatrix}.$$

This system is stable biphasic in z; see Fig. F6(b). At first sight, it seems as though our results are silent on this system; however, we can extend our results by treating u as a variable.

Consider the following system with control v instead:

$$\begin{aligned} \dot{x}_0 &= -x_0 + v, \qquad x_0(0) = v \\ \dot{x} &= -x + x_0 \\ \dot{y} &= -y + x_0 \\ \dot{z} &= -z + x - y^2 z. \end{aligned} \tag{F14}$$

The J-graph of this extended input-output system is Fig. F6(c). Corollary III.14 applies; $z^*(v)$, where $u = v$, is stable biphasic implies the existence of an IFFL, or both types of FBLs. Note the presence of an IFFL from x_0 (formally the control u) to the output z. Thus, to apply our results, we need to include in the J-graph a node for any control that influences more than one variable.

((a)) ((b)) ((c))

Fig. F6: (a) J-graph of the input-output system (F13) with multiple inputs. (b) Its steady state response $z^*(u)$ is non-monotonic. (c) The J-graph of the extended input-output system (F14), where $x_0 = u$. It contains an IFFL, which is necessary for the biphasic response.